1.

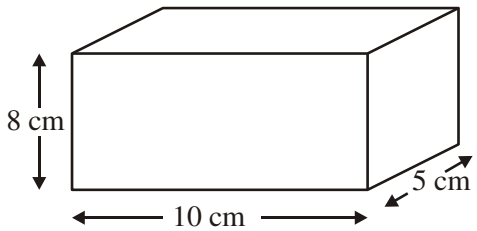

Diagram **NOT** accurately drawn

The diagram shows a cuboid of dimensions 10cm × 8cm × 5cm.

Work out the total surface area of the cuboid.

State the units with your answer.

……

(Total 4 marks)

2.

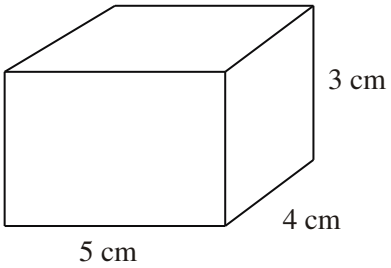

Diagram **NOT** accurately drawn

The diagram shows a solid cuboid which is 5 cm by 4 cm by 3 cm.

What is the total surface area of this cuboid?

State the units with your answer.

……

(Total 4 marks)

3.

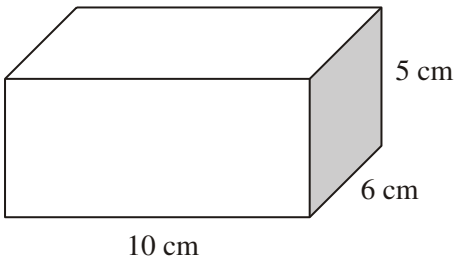

Diagram **NOT** accurately drawn

Here is a cuboid.

What is the total surface area of the cuboid?

State the units with your answer.

……

(Total 4 marks)

4.

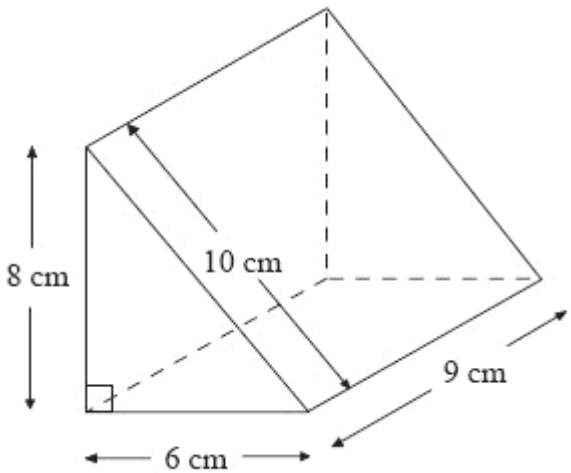

Diagram **NOT** accurately drawn

Work out the surface area of the triangular prism.
State the units with your answer.

……

(Total 4 marks)

5.

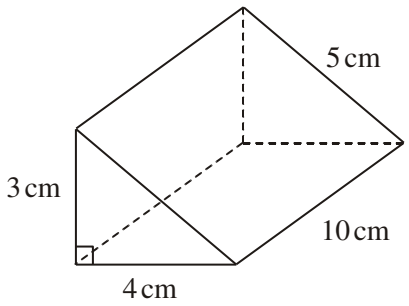

Diagram **NOT** accurately drawn

What is the total surface area of the triangular prism?

Work out the surface area of the triangular prism.
State the units with your answer.

.....

(Total 4 marks)

6.

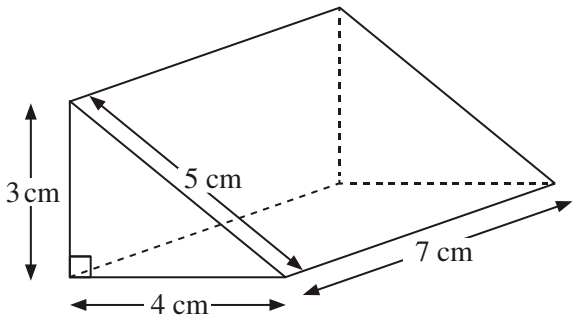

Diagram **NOT** accurately drawn

Work out the total surface area of the triangular prism.

..... cm^2

(Total 3 marks)

7.

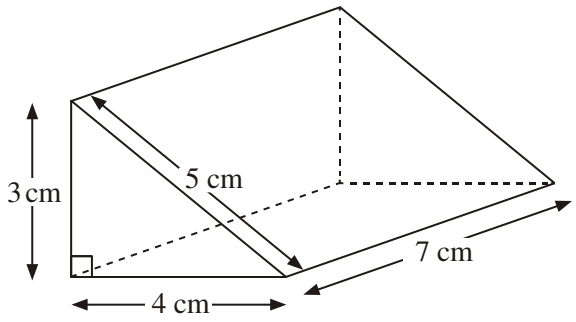

Diagram **NOT** accurately drawn

Work out the total surface area of the triangular prism.
Give the units with your answer.

.....

(Total 4 marks)

8.

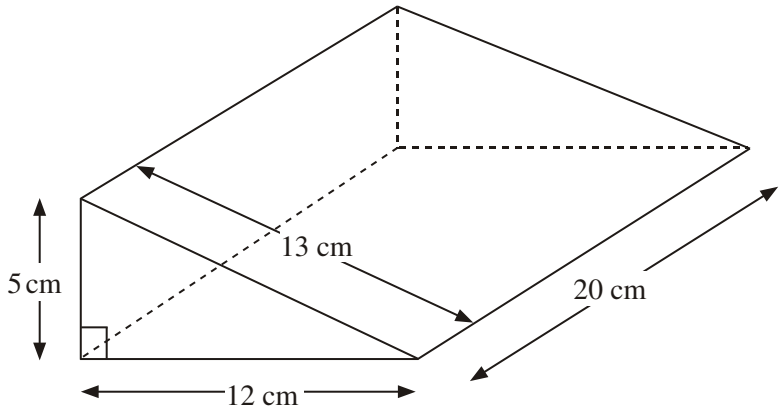

Diagram **NOT** accurately drawn

The diagram shows a right-angled triangular prism.

Work out the surface area of the triangular prism.

..... cm^2

(Total 3 marks)

9.

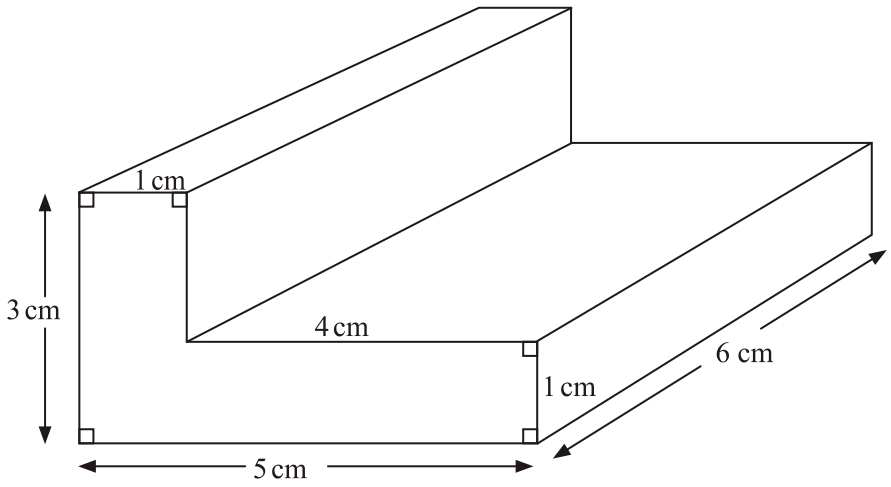

Diagram **NOT** accurately drawn

Work out the total surface area of the L-shaped prism.
State the units with your answer.

.....

(Total 4 marks)